STEPPING STONE SCHOOL

CLASS: LOWER KG **WORKSHEET: 65**
DATE: 12.02.2021 **SUBJECT: MATHEMATICS** **TIME LIMIT: 30MINS**

I.

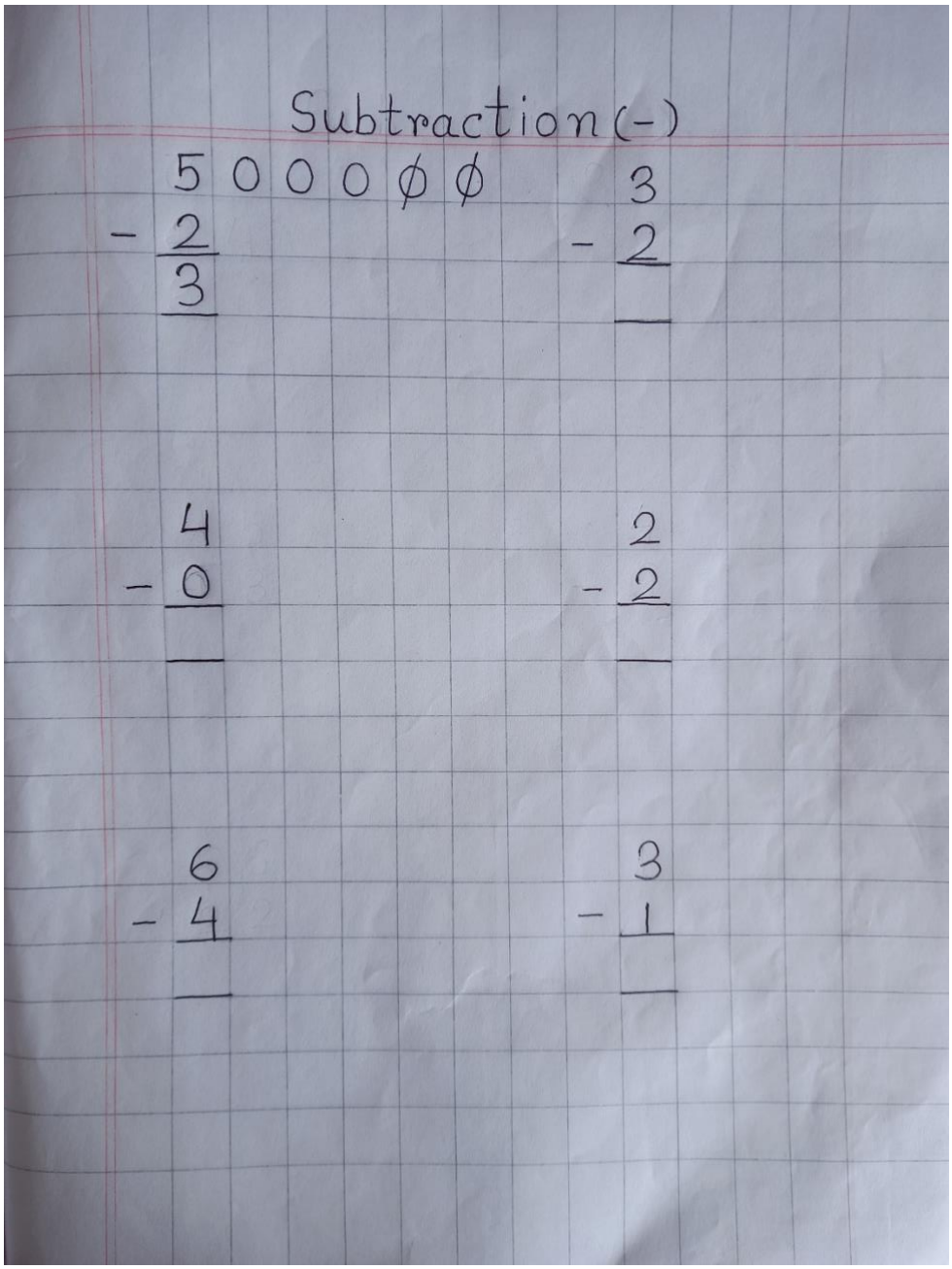

SUBTRACTION:

II.

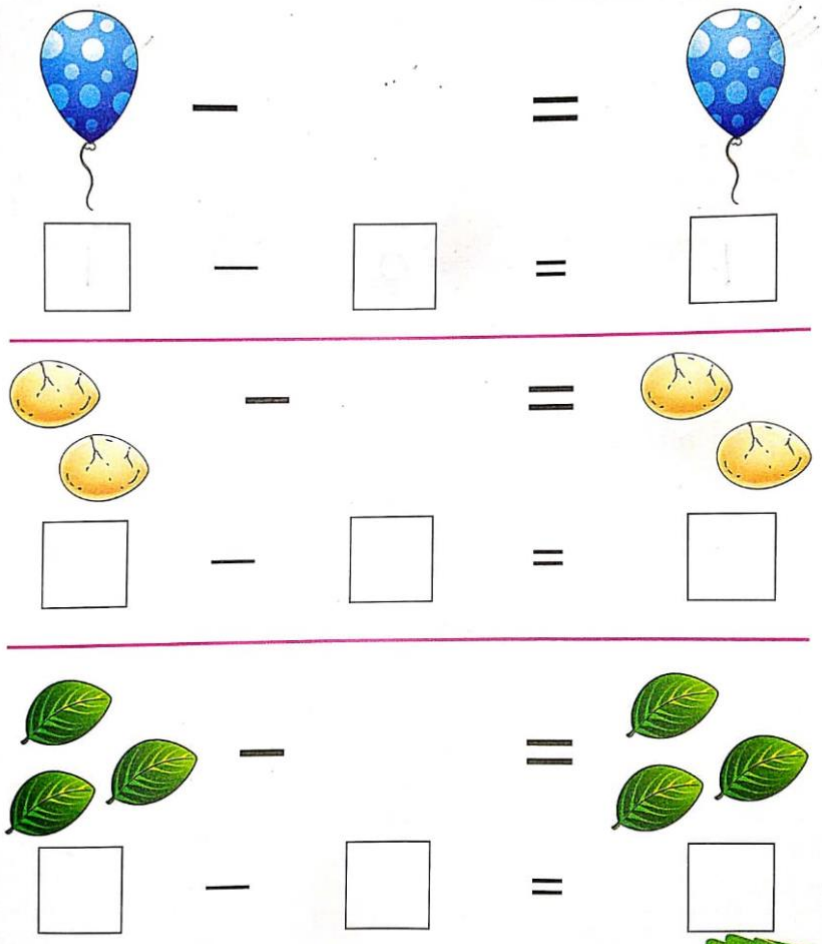

COUNT THE PICTURES, WRITE THE NUMBERS AND SUBTRACT 0 IN YOUR *(Learning Link Maths Book – level B)* IN (PAGE NO. 43):-

Count the pictures, write the numbers and subtract 0.

ACTIVITY TIME

Note to teacher:
Explain the concept of subtracting '0' to a number by given examples.

III.

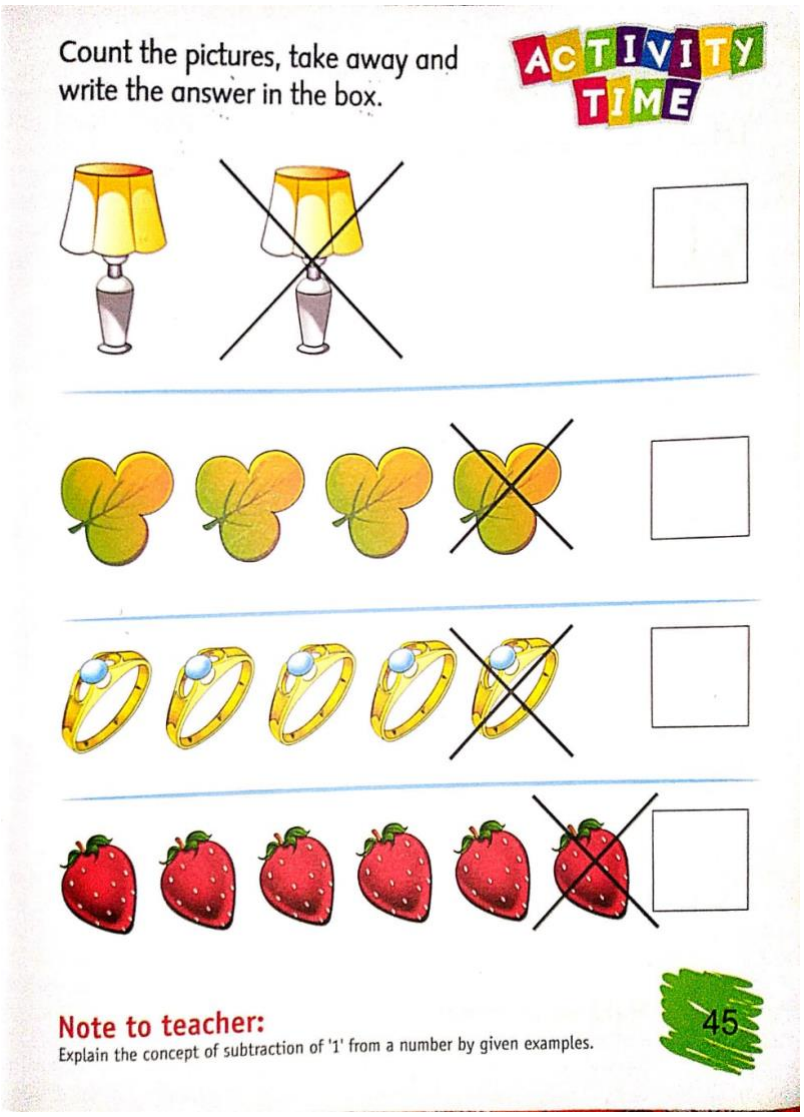

COUNT THE PICTURES, TAKE AWAY AND WRITE THE ANSWER IN THE BOX IN YOUR *(Learning Link Maths Book – level B)* IN (PAGE NO. 45):-

Count the pictures, take away and write the answer in the box.

ACTIVITY TIME

Note to teacher:
Explain the concept of subtraction of '1' from a number by given examples.

45

PLEASE CLICK ON THE LINK FOR THE VIDEO:

https://youtu.be/FZp8NVFosuM

Note for parents:-

Copy QUESTION NO. I in the checked line notebook 2 and then let your child solve it under your supervision. Also assist your child to do QUESTION NO. II and QUESTION NO. III in the book mentioned above with the date written at the top of the page.